Mathematics

To compare and order three numbers within 20

Independent task

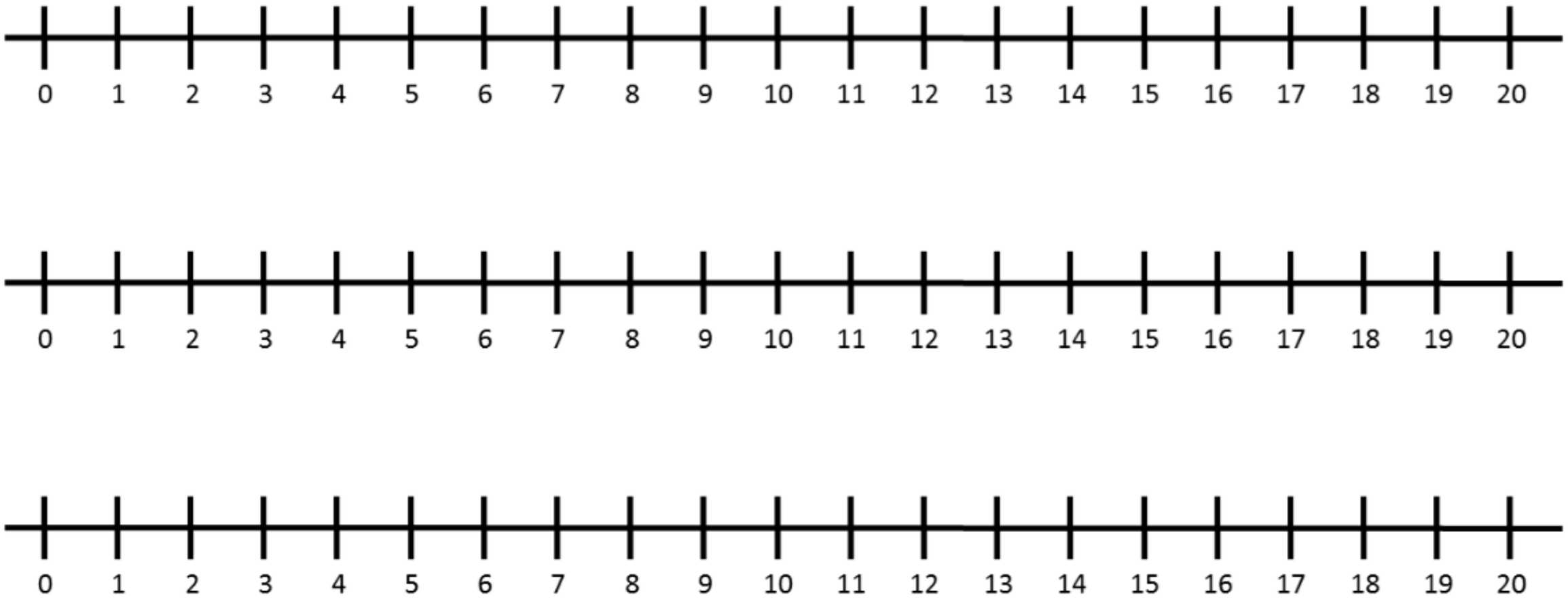

Independent task

1

14

2

17

12

20

6

13

7

19

3

16

9

8

15

5

11

10

4

18

Sentence structure

____ is greater than ____ because it has ___ tens and ____ ones.

____ is smaller than ____ because it has ___ tens and ____ ones.

___ is the greatest number of the three I compared.

___ is the smallest number of the three I compared.