Name: Date:

Reading and writing the time to o'clock and half past

1: Which clock is showing half past four?

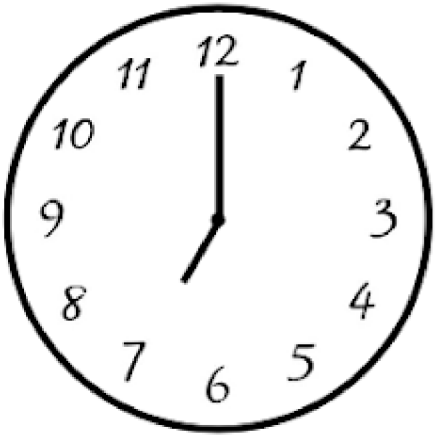

A

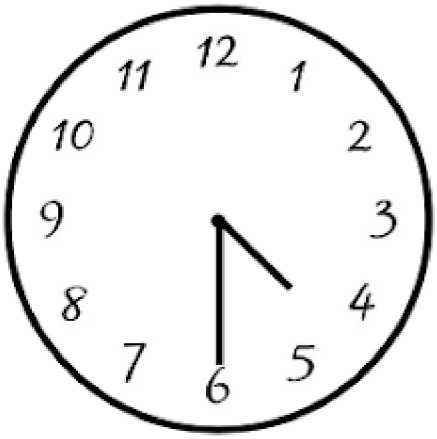

B

2: Which clock is showing one o'clock?

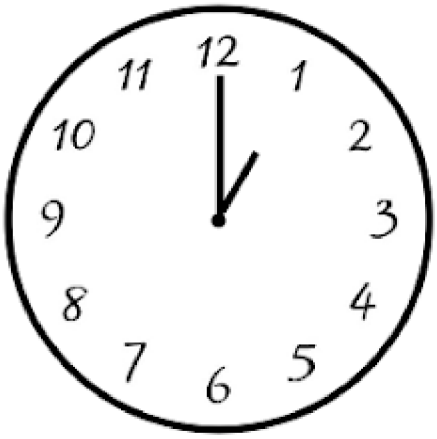

A

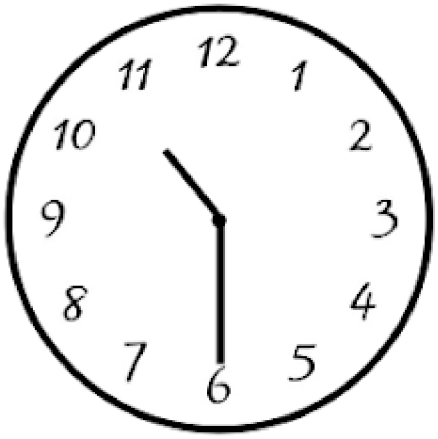

B

3:

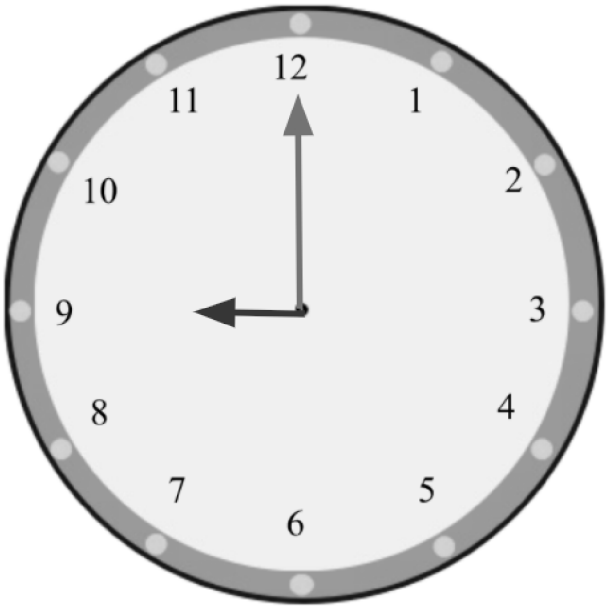

True or false. The clock below is showing half past 9?

- True
- False

4:

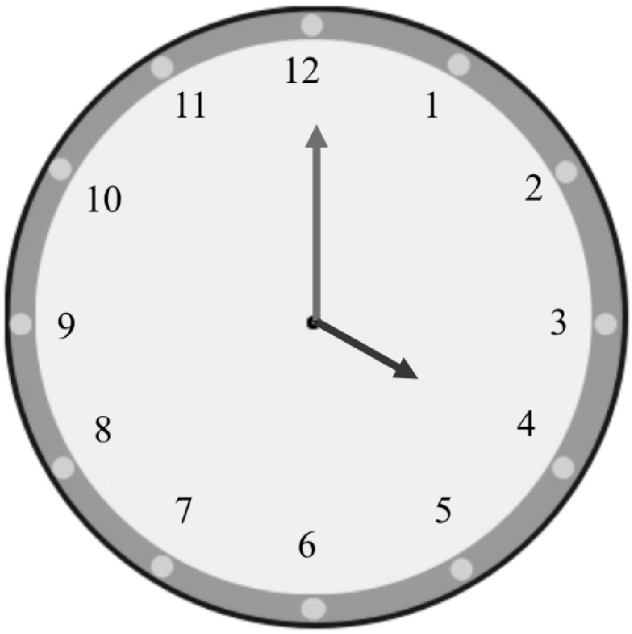

True or false. The clock below is showing four o'clock?

- True
- False

Last updated: Thursday, June 24, 2021 1:16 PM